NAME _____ PERIOD _____

1-

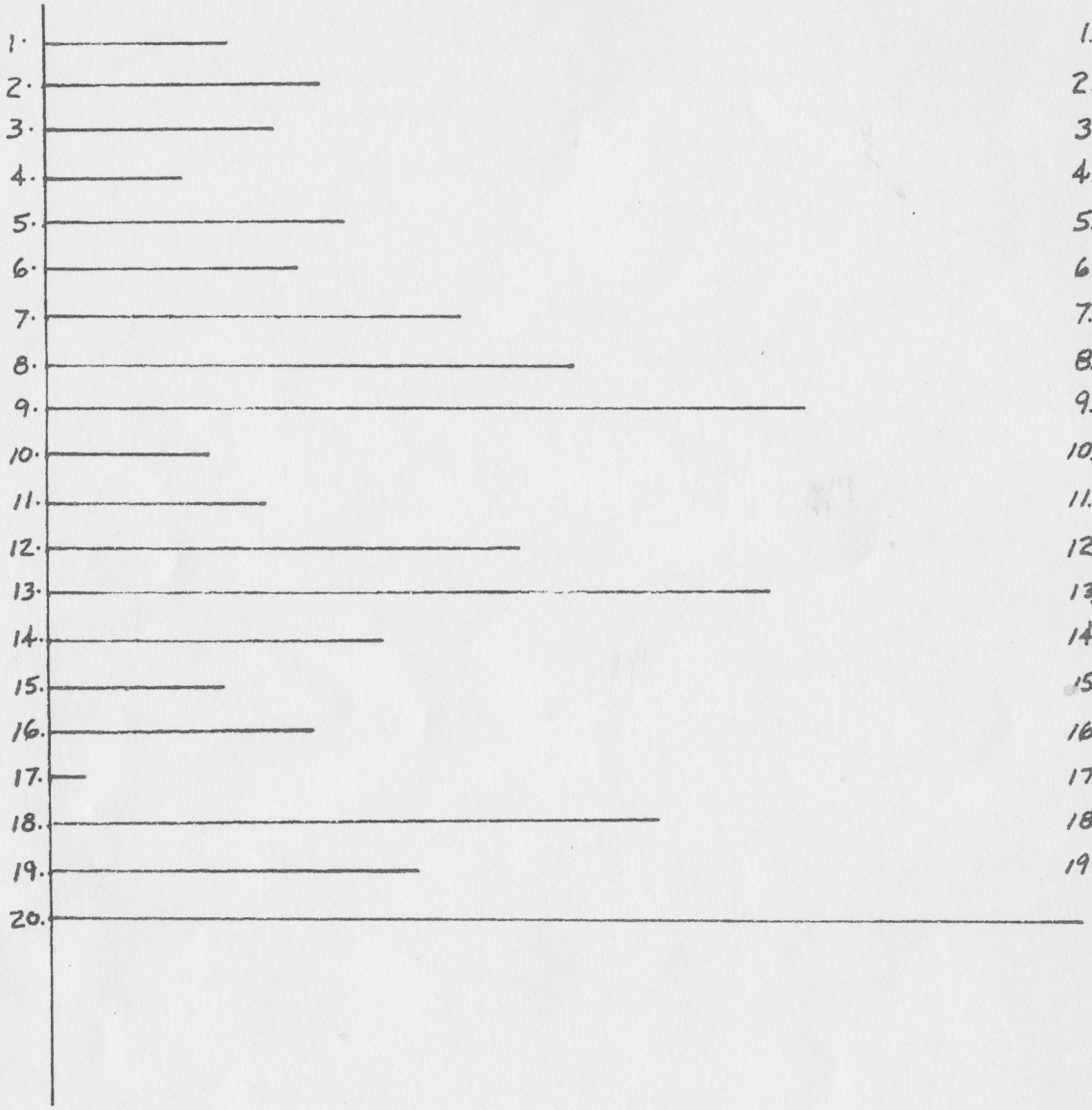

20 MEASURE THESE LINES TO THE NEAREST 1/16"

1. _____
2. _____
3. _____
4. _____
5. _____
6. _____
7. _____
8. _____
9. _____
10. _____
11. _____
12. _____
13. _____
14. _____
15. _____
16. _____
17. _____
18. _____
19. _____
20. _____

21.

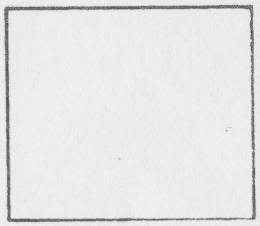

FIND THE PERIMETER

= _____

22.

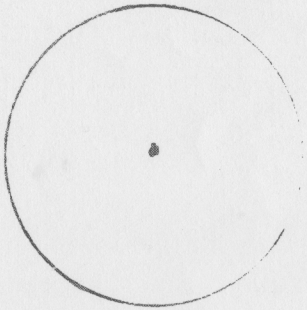

FIND THE DIAMETER

= _____

23. DIVIDE THE LINE INTO 4 EQUAL PARTS

_____

24. HOW LONG IS EACH PART OF THE LINE ABOVE = _____

25. HOW MANY INCHES ARE THERE IN 8 FEET = _____